Activity for all to complete.

Telling the Time

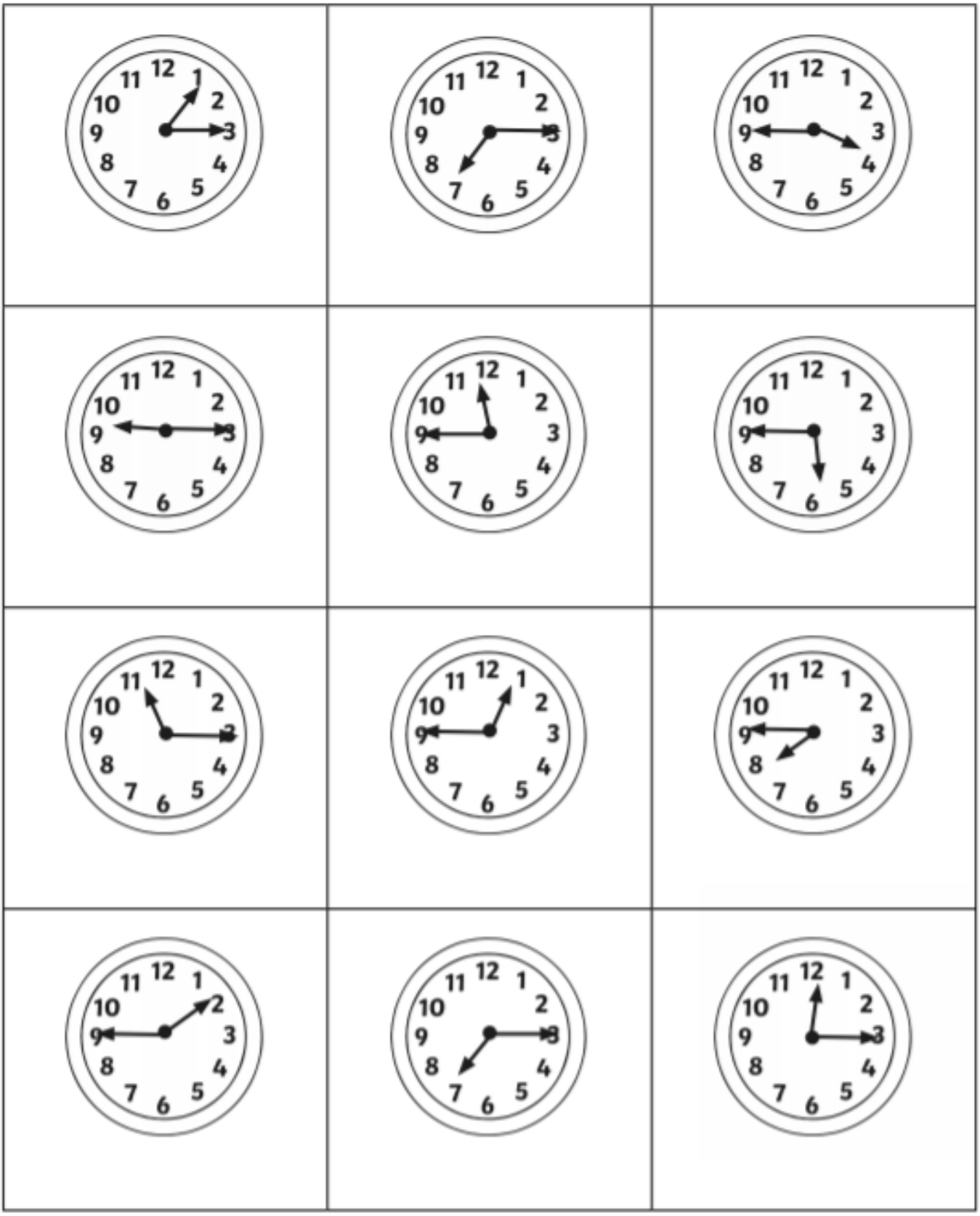

Write down the time each clock is showing on the line underneath.

Green

Draw a line down the middle of the page in your maths book. On one side, write quarter to and on the other side write quarter past.

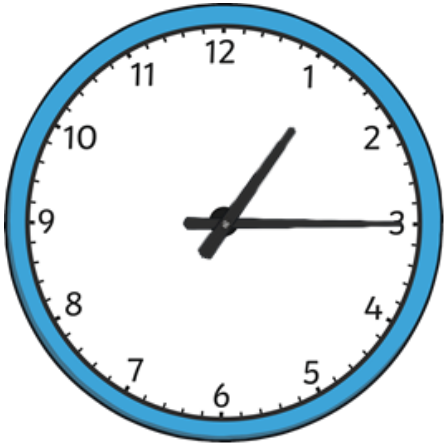

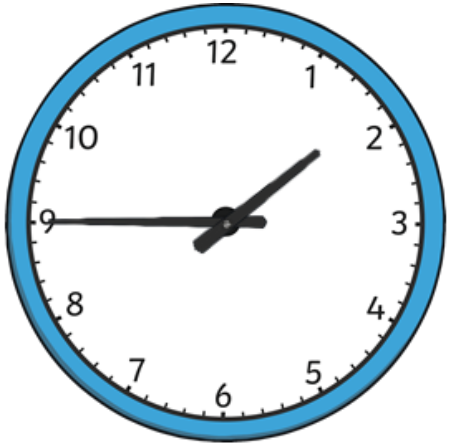

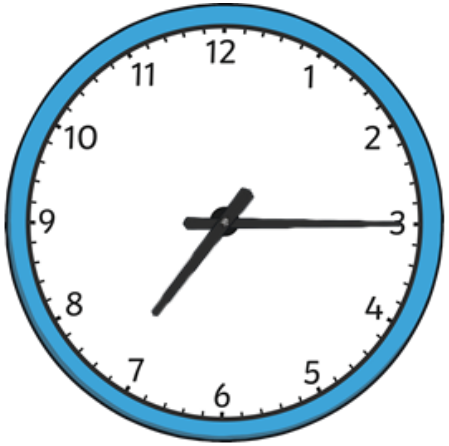

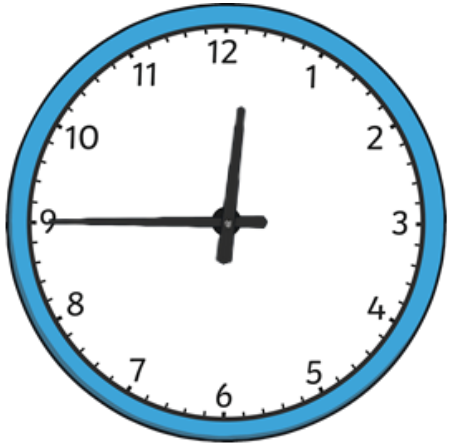

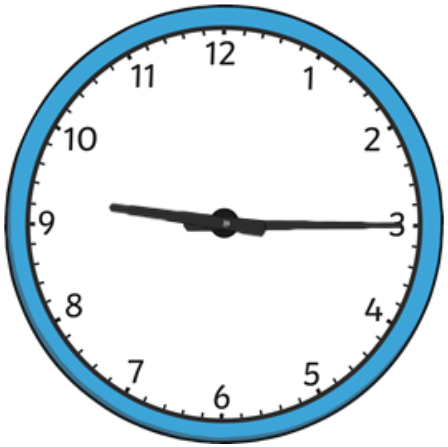

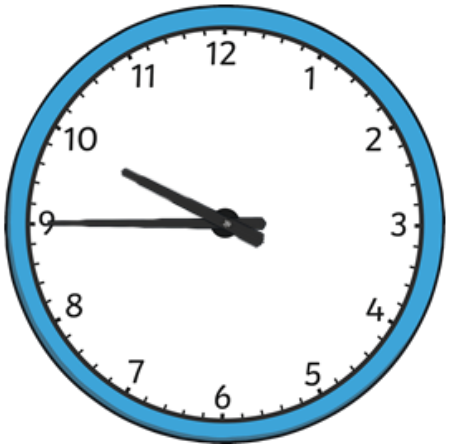

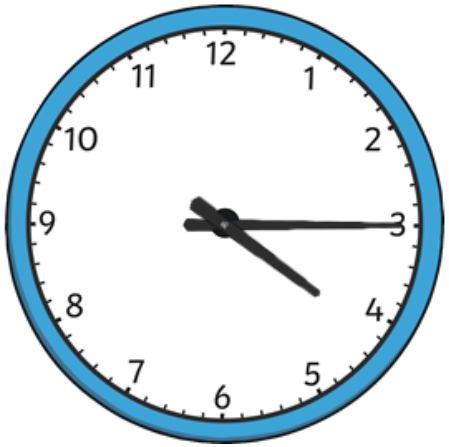

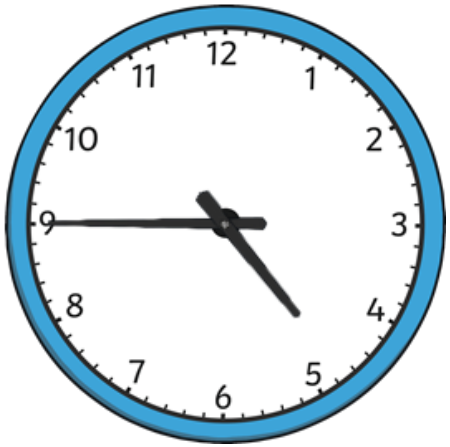

Cut out the pictures of the clocks and stick them in quarter past or quarter to.

Orange

Dinner Time at Dinosaur Park

To draw clock hands to show quarter past and quarter to the hours.

Add the minute hand to the clocks on the timetable so the visitors at Dinosaur Park know when to go and see the dinosaurs eat.

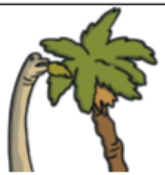 Brachiosaurus	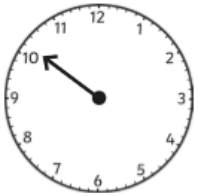	quarter past 10
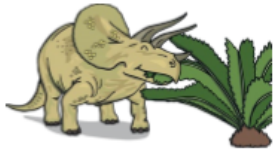 Triceratops	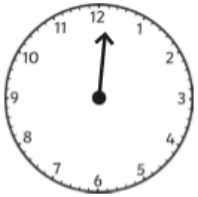	quarter past 12
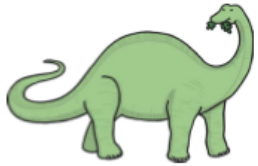 Apatosaurus	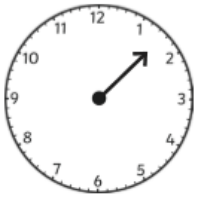	half past 1
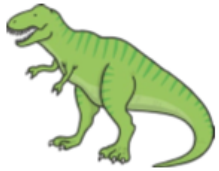 Tyrannosaurus rex	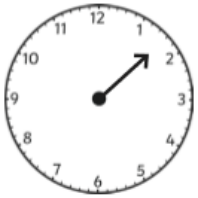	quarter to 2
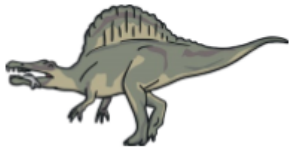 Spinosaurus	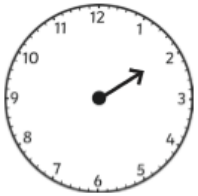	2 o'clock

Dinner Time at Dinosaur Park

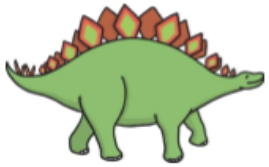 Stegosaurus	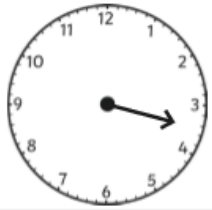	half past 3
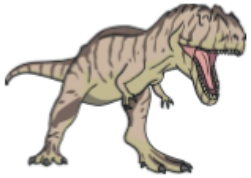 Gigantosaurus	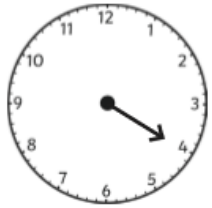	4 o'clock
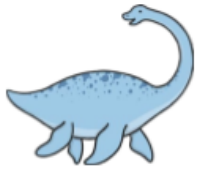 Plesiosaur	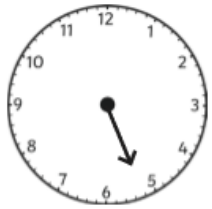	quarter past 5
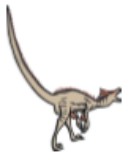 Velociraptor	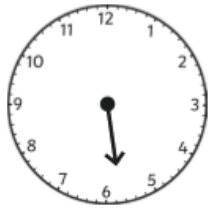	quarter to 6
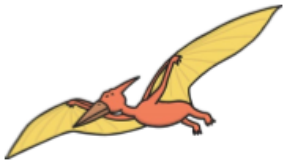 Pterodactyl	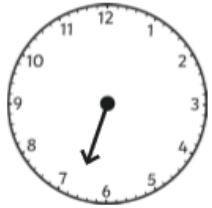	half past 6

Red

Dinner Time at Dinosaur Park

To draw clock hands to show quarter past and quarter to the hours.

This timetable shows the times that the following dinosaurs get fed at Dinosaur Park.

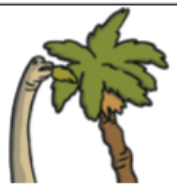 Brachiosaurus	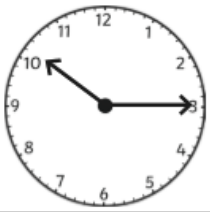	quarter past 10
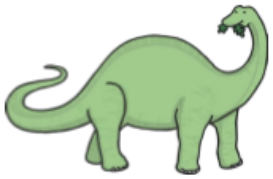 Apatosaurus	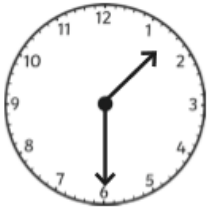	half past 1
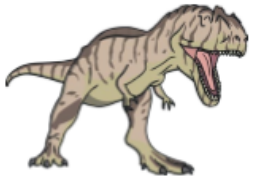 Gigantosaurs	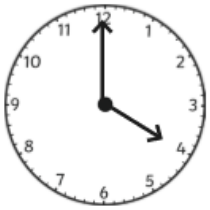	4 o'clock
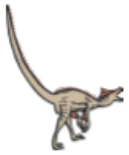 Velociraptor	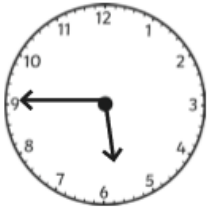	quarter to 6
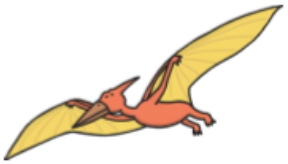 Pterodactyl	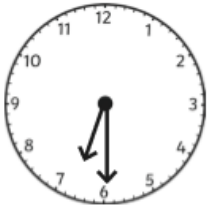	half past 6

Dinner Time at Dinosaur Park

1.

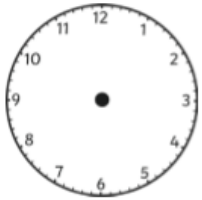

The stegosaurus gets fed half an hour after the brachiosaurus. What time does the stegosaurus get fed? Draw the hands on the clock to show the correct time.

2.

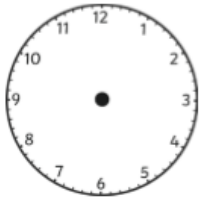

A school trip arrives 15 minutes early to watch the apatasaurus getting fed. What time do they arrive?

3.

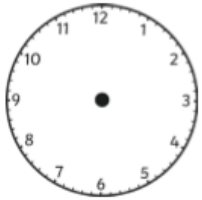

The feeder at Dinosaur Zoo is running 15 minutes late to feed the pterodactyls. What time will they get fed?

4.

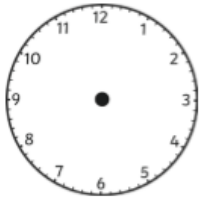

The plesiosaurs get fed 2 hours after the velociraptors. What time will they get fed?